Simplifying Fractions Chart

Shape	Shaded Fraction	Fraction Name in Words	Simplified Fraction	Simplified Fraction Name in Words
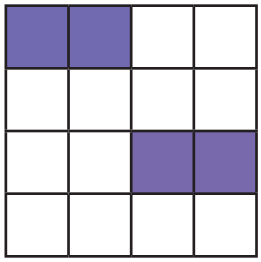				
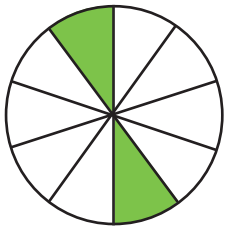				
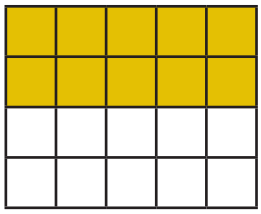				
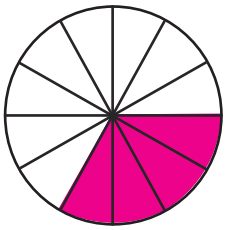				
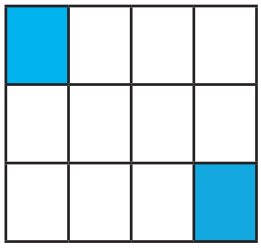				
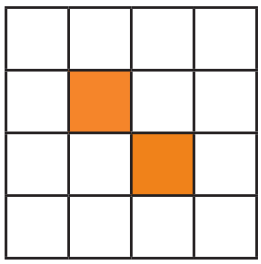				

Simplifying Fractions Chart

Shape	Shaded Fraction	Fraction Name in Words	Simplified Fraction	Simplified Fraction Name in Words
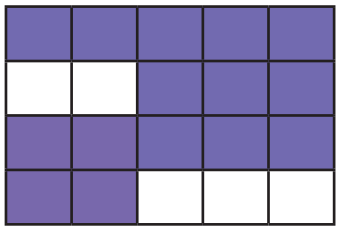				
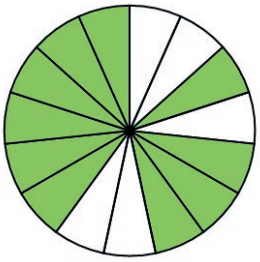				
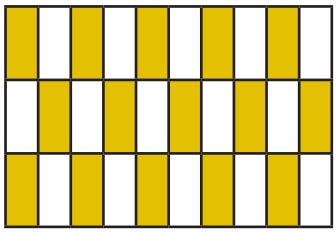				
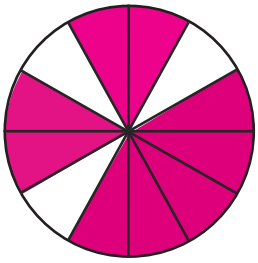				
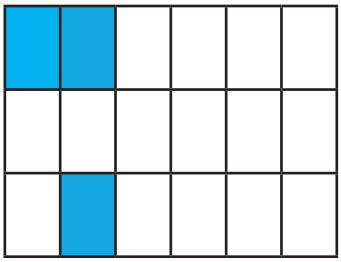				
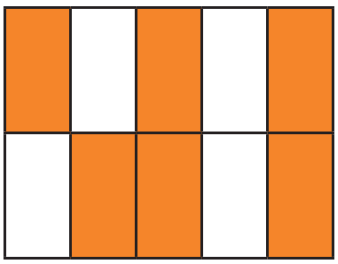				

visit twinkl.com

Simplifying Fractions Chart

Shape	Shaded Fraction	Fraction Name in Words	Simplified Fraction	Simplified Fraction Name in Words
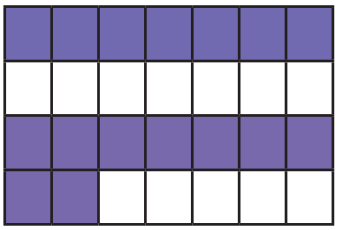				
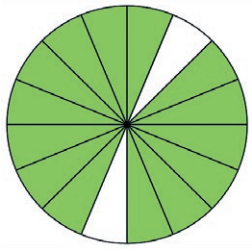				
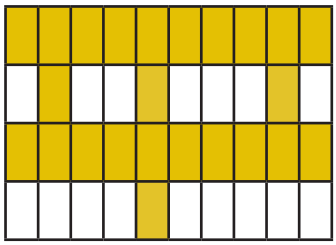				
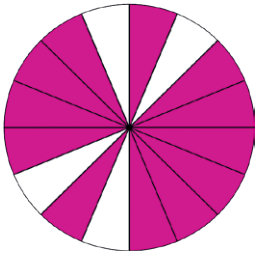				
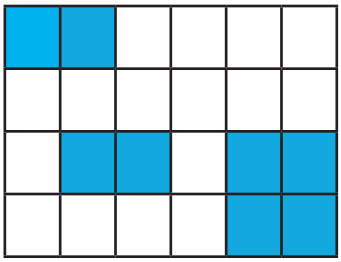				
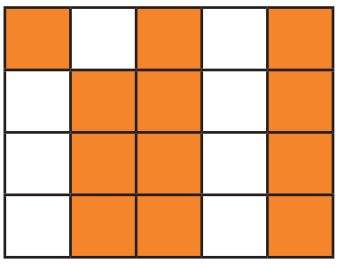				

visit twinkl.com

Simplifying Fractions Chart - Answers

Shape	Shaded Fraction	Fraction Name in Words	Simplified Fraction	Simplified Fraction Name in Words
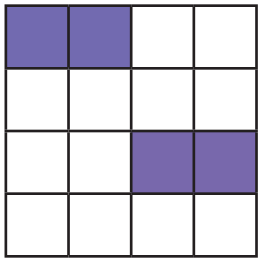	$\frac{4}{16}$	four sixteenths	$\frac{1}{4}$	one quarter
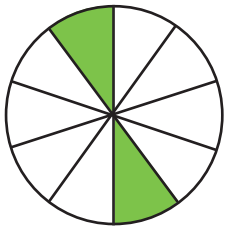	$\frac{2}{10}$	two tenths	$\frac{1}{5}$	one fifth
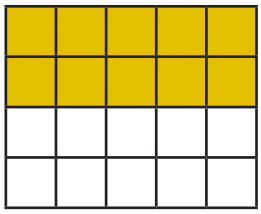	$\frac{10}{20}$	ten twentieths	$\frac{1}{2}$	one half
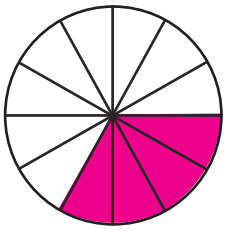	$\frac{4}{12}$	four twelfths	$\frac{1}{3}$	one third
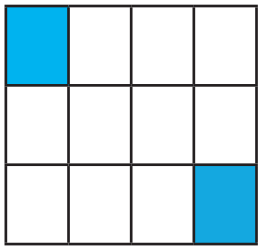	$\frac{2}{12}$	two twelfths	$\frac{1}{6}$	one sixth
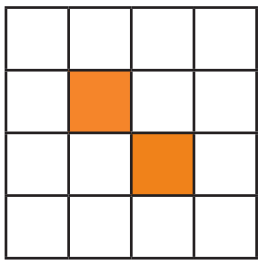	$\frac{2}{16}$	two sixteenths	$\frac{1}{8}$	one eighth

Simplifying Fractions Chart - Answers

Shape	Shaded Fraction	Fraction Name in Words	Simplified Fraction	Simplified Fraction Name in Words
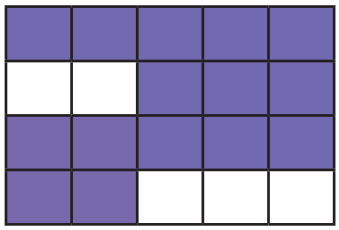	$\frac{15}{20}$	fifteen twentieths	$\frac{3}{4}$	three quarters
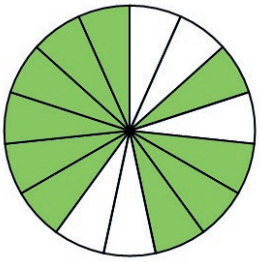	$\frac{10}{15}$	ten fifteenths	$\frac{2}{3}$	two thirds
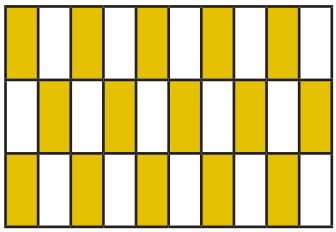	$\frac{15}{30}$	fifteen thirtieths	$\frac{1}{2}$	one half
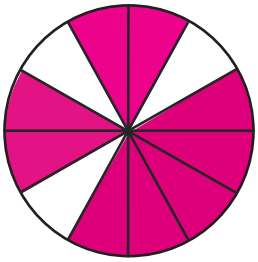	$\frac{9}{12}$	nine twelfths	$\frac{3}{4}$	three quarters
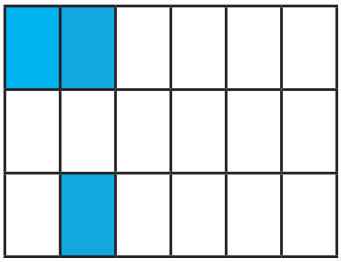	$\frac{3}{18}$	three eighteenths	$\frac{1}{6}$	one sixth
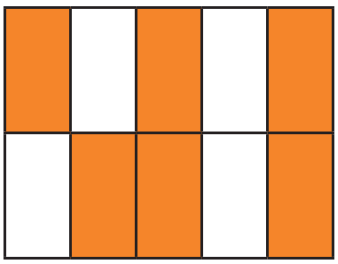	$\frac{6}{10}$	six tenths	$\frac{3}{5}$	three fifths

Simplifying Fractions Chart - **Answers**

Shape	Shaded Fraction	Fraction Name in Words	Simplified Fraction	Simplified Fraction Name in Words
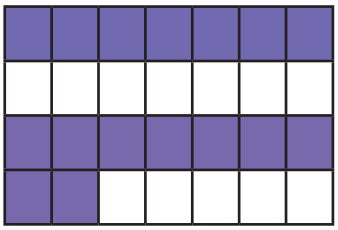	$\frac{16}{28}$	sixteen twenty-eighths	$\frac{4}{7}$	four sevenths
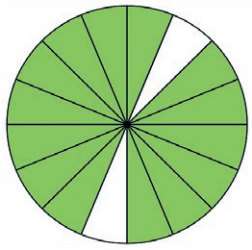	$\frac{14}{16}$	fourteen sixteenths	$\frac{7}{8}$	seven eighths
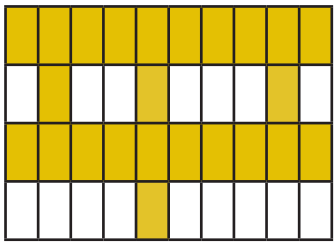	$\frac{24}{40}$	twenty-four fortieths	$\frac{3}{5}$	three fifths
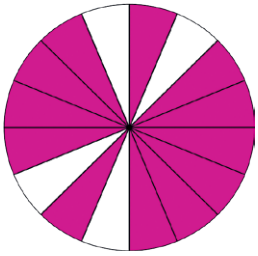	$\frac{12}{16}$	twelve sixteenths	$\frac{3}{4}$	three quarters
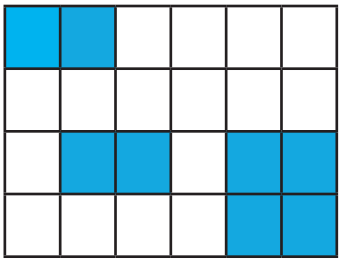	$\frac{8}{24}$	eight twenty-fourths	$\frac{1}{3}$	one third
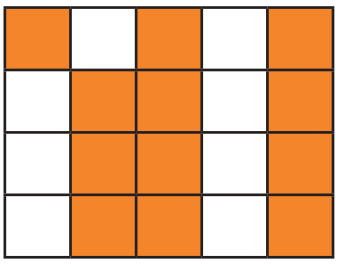	$\frac{12}{20}$	twelve twentieths	$\frac{3}{5}$	three fifths